Honors Geometry

Notes Section 7.1

Apply the Pythagorean Theorem

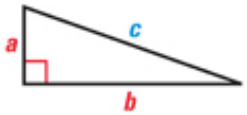

THEOREM 7.1 Pythagorean Theorem

In a right triangle, the square of the length of the hypotenuse is equal to the sum of the squares of the lengths of the legs.

$c^2 = a^2 + b^2$

EXAMPLE 1

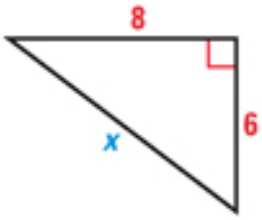

Find the length of the hypotenuse.

EXAMPLE 2

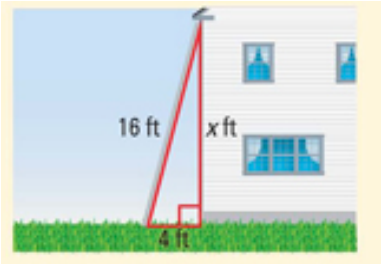

A 16 foot ladder rests against the side of the house, and the base of the ladder is 4 feet away. Approximately how high above the ground is the top of the ladder?

EXAMPLE 3

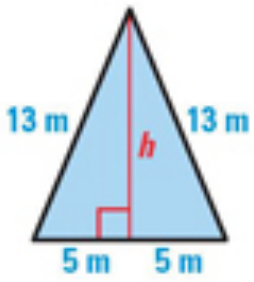

Find the area of the isosceles triangle with side lengths 10m, 13m & 13m.

EXAMPLE 4

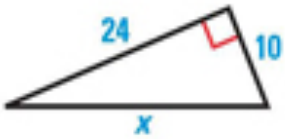

Find the length of the hypotenuse of the right triangle.